Name_____ Class_____ Roll_____

Division Problem

Divide and circle the object into your resultant quotient

a.

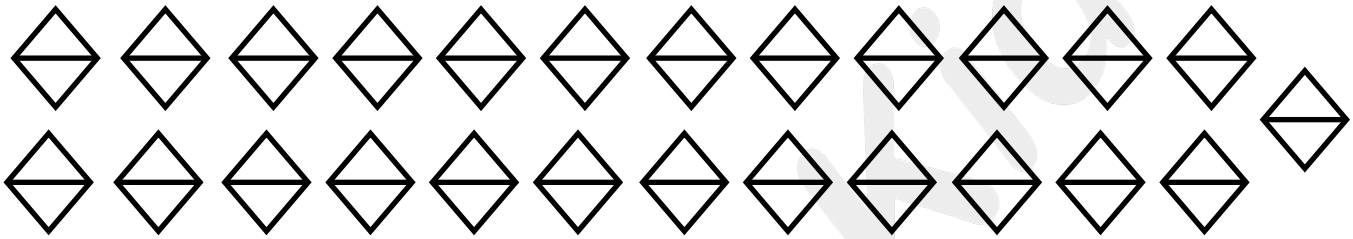

25 ÷ 5 =

b.

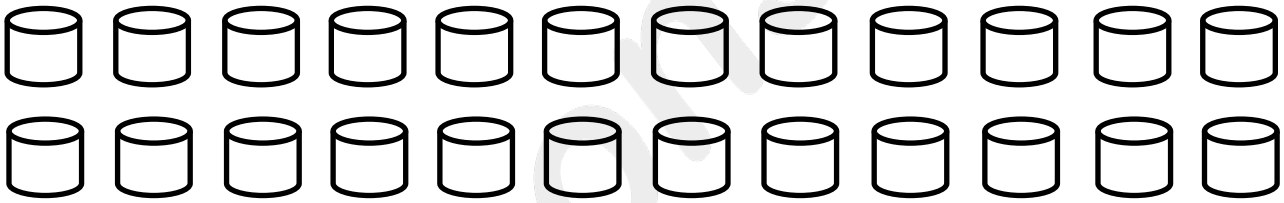

24 ÷ 8 =

b.

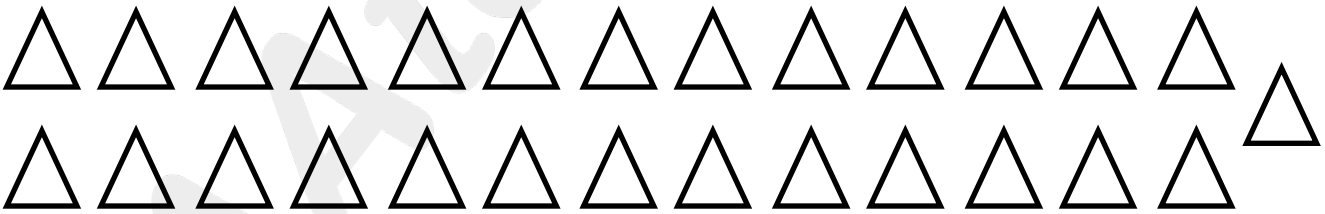

27 ÷ 9 =

b.

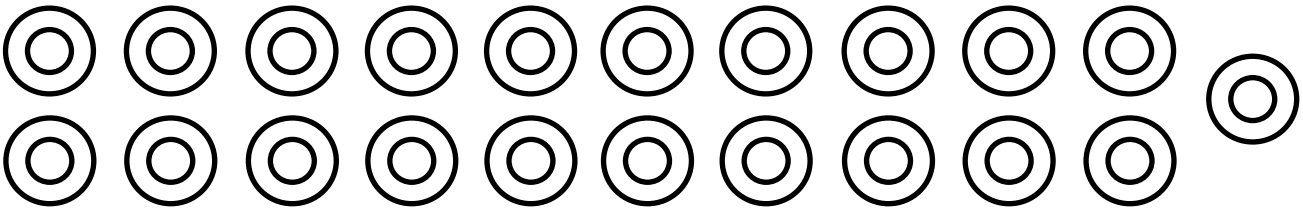

21 ÷ 3 =

AAtoons Kids